Όνομα : _____

2.2 Γεωμετρικά σχήματα (2)

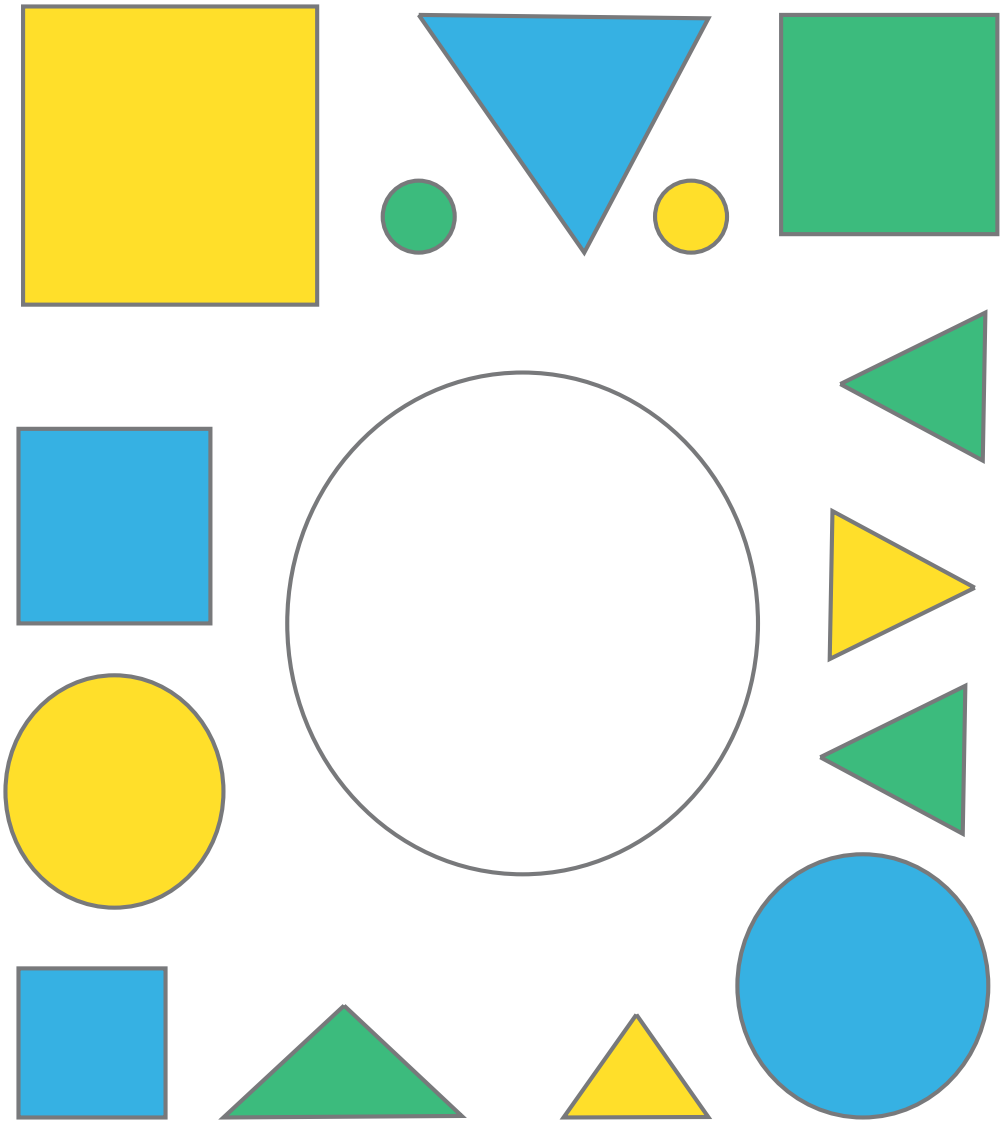

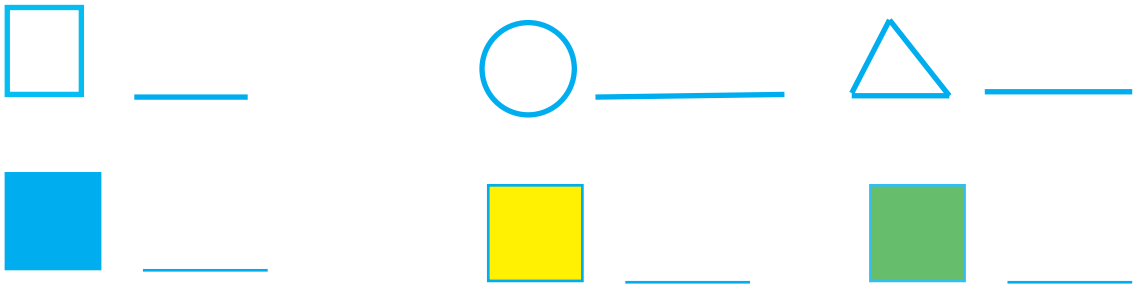

- *Πόσα είναι;*

- Ποιος χρωματίζει περισσότερο;

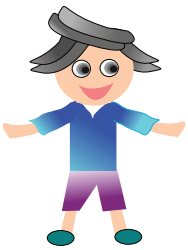

← Εγώ χρωματίζω 5 από αυτά τα τετράγωνα.

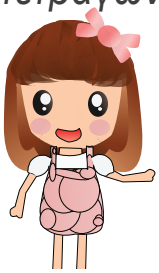

← Κι εγώ χρωματίζω 5 από αυτά εδώ τα τετράγωνα!